"What's My Rule?"

Lesson 8-2

DATE

Find the rule and the missing numbers.
Use the number grid if you like.

1

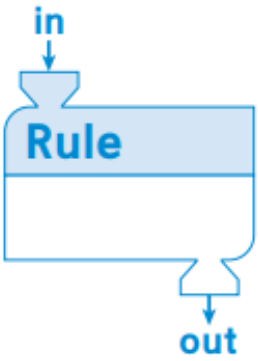

in	out
14	15
22	23
4	
	19

2

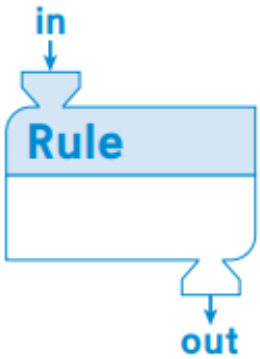

in	out
11	19
24	32
10	
	37

3

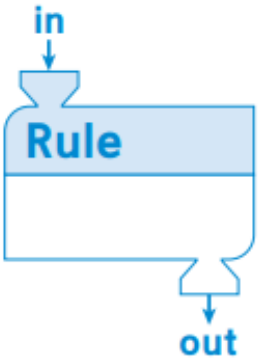

in	out
13	3
51	41
	8
29	

4

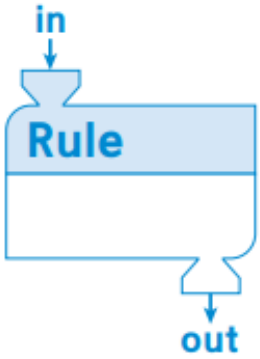

in	out
23	33
15	25
7	
37	

5 How can you find the rule in Problem 4?

_____

_____

_____

_____